Name: _____ Date: _____

Telling the Time – Quarter Past and Quarter To

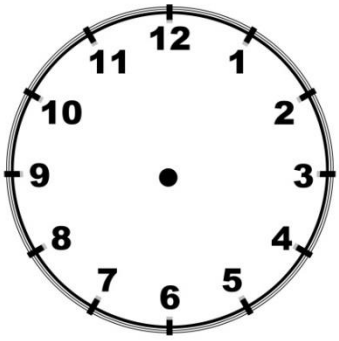

Show the time by drawing the hour hand and minute hands on the clock faces.

12:15

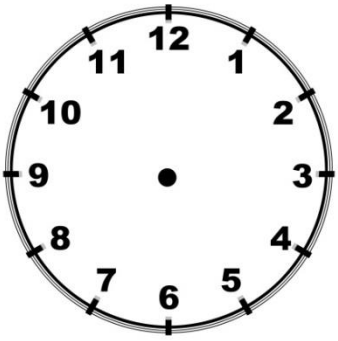

11:45

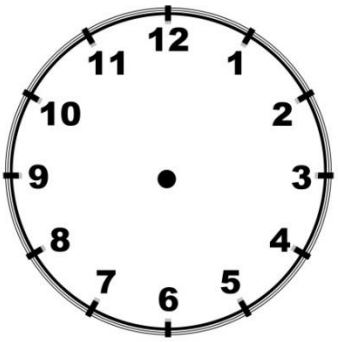

3:45

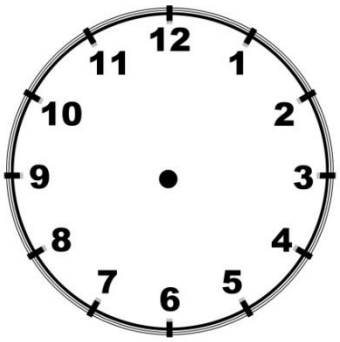

5:15

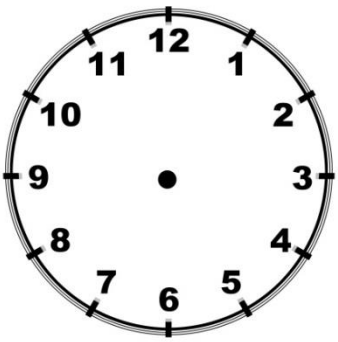

7:15

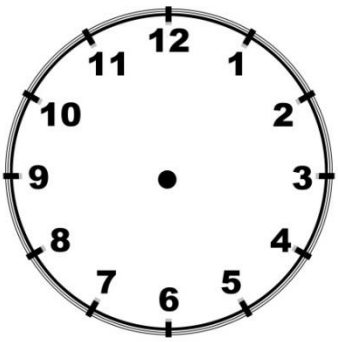

4:45

www.educationwithfun.com